**Cambridge International Examinations**
Cambridge International General Certificate of Secondary Education

**CHEMISTRY** **0620/11**

Paper 1 Multiple Choice **October/November 2014**

**45 Minutes**

Additional Materials: Multiple Choice Answer Sheet
Soft clean eraser
Soft pencil (type B or HB is recommended)

**READ THESE INSTRUCTIONS FIRST**

Write in soft pencil.
Do not use staples, paper clips, glue or correction fluid.
Write your name, Centre number and candidate number on the Answer Sheet in the spaces provided unless this has been done for you.
DO **NOT** WRITE IN ANY BARCODES.

There are **forty** questions on this paper. Answer **all** questions. For each question there are four possible answers **A**, **B**, **C** and **D**.
Choose the **one** you consider correct and record your choice in **soft pencil** on the separate Answer Sheet.

**Read the instructions on the Answer Sheet very carefully.**

Each correct answer will score one mark. A mark will not be deducted for a wrong answer.
Any rough working should be done in this booklet.
A copy of the Periodic Table is printed on page 16.
Electronic calculators may be used.

The syllabus is approved for use in England, Wales and Northern Ireland as a Cambridge International Level 1/Level 2 Certificate.

This document consists of **13** printed pages and **3** blank pages.


© UCLES 2014


https://xtremepape.rs/

**1** Which statement is an example of diffusion?

**A** A kitchen towel soaks up some spilt milk.

**B** Ice cream melts in a warm room.

**C** Pollen from flowers is blown by the wind.

**D** The smell of cooking spreads through a house.

**2**

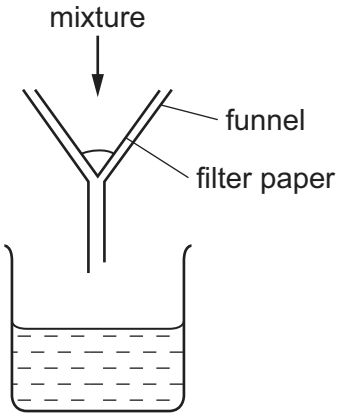

A mixture is separated using the apparatus shown.

What is the mixture?

**A** aqueous copper chloride and copper

**B** aqueous copper chloride and sodium chloride

**C** ethane and methane

**D** ethanol and water

**3** Ethanol is made by fermentation.

How is ethanol obtained from the fermentation mixture?

**A** chromatography

**B** crystallisation

**C** electrolysis

**D** fractional distillation

**4** What is different for isotopes of the same element?

**A** nucleon number

**B** number of electron shells

**C** number of electrons in the outer shell

**D** proton number

© UCLES 2014


https://xtremepape.rs/

**5**

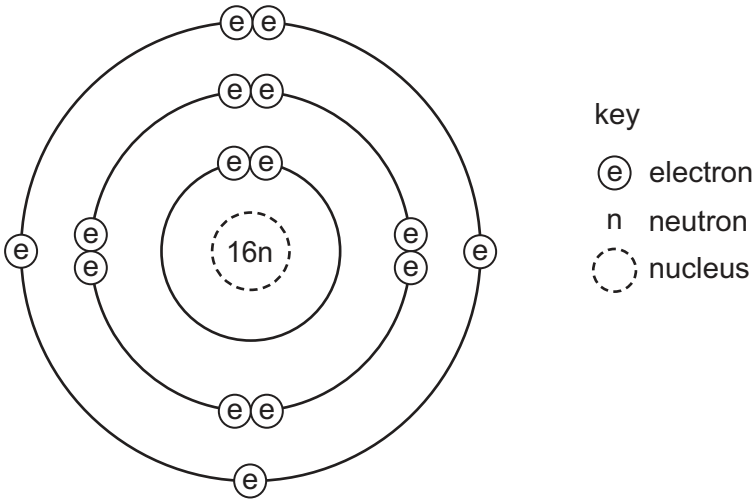

Which element has the atomic structure shown?

**A** A*l* **B** P **C** S **D** Si

**6** Slate has a layered structure and can easily be split into thin sheets.

Which diagram shows a structure most like that of slate?

**A**

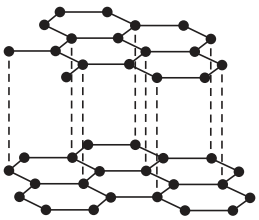

**B**

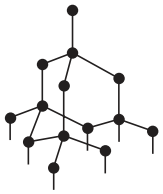

**C**

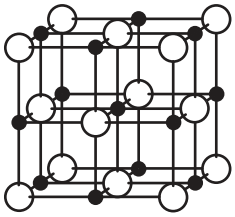

**D**

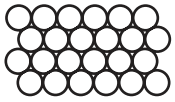

**7** Sodium chloride is an ionic solid.

Which statement is **not** correct?

**A** Ions are formed when atoms lose or gain electrons.

**B** Ions in sodium chloride are strongly held together.

**C** Ions with the same charge attract each other.

**D** Sodium chloride solution can conduct electricity.



https://xtremepape.rs/

**8** Caesium chloride and rubidium bromide are halide compounds of Group I elements.

Caesium chloride has the formula ……1……, a relative formula mass ……2…… that of rubidium bromide and bonds that are ……3…… .

Which words correctly complete gaps 1, 2 and 3?

| | 1 | 2 | 3 |
|---|---|---|---|
| **A** | CaC*l* | different from | ionic |
| **B** | CaC*l* | the same as | covalent |
| **C** | CsC*l* | different from | ionic |
| **D** | CsC*l* | the same as | covalent |

**9** How many atoms of hydrogen are there in a molecule of ethanol, $C_2H_5OH$?

**A** 1 **B** 2 **C** 5 **D** 6

**10** Iron forms an oxide with the formula $Fe_2O_3$.

What is the relative formula mass of this compound?

**A** 76 **B** 100 **C** 136 **D** 160

**11** Which metal could **not** be used for electroplating by using an aqueous solution?

**A** chromium

**B** copper

**C** silver

**D** sodium

**12** Which products are formed at the electrodes when a concentrated solution of sodium chloride is electrolysed?

| | cathode (–) | anode (+) |
|---|---|---|
| **A** | hydrogen | chlorine |
| **B** | hydrogen | oxygen |
| **C** | sodium | chlorine |
| **D** | sodium | oxygen |

© UCLES 2014


https://xtremepape.rs/

**13** Which statements about exothermic and endothermic reactions are correct?

1 During an exothermic reaction, heat is given out.

2 The temperature of an endothermic reaction goes up because heat is taken in.

3 Burning methane in the air is an exothermic reaction.

**A** 1, 2 and 3 **B** 1 and 2 only **C** 1 and 3 only **D** 2 and 3 only

**14** A power station was designed to burn gaseous fuels only.

Which two substances could be used?

**A** carbon dioxide and hydrogen

**B** carbon dioxide and $^{235}U$

**C** hydrogen and methane

**D** methane and $^{235}U$

**15** The rate of a reaction depends on temperature, concentration, particle size and catalysts.

Which statement is **not** correct?

**A** Catalysts can be used to increase the rate of reaction.

**B** Higher concentration decreases the rate of reaction.

**C** Higher temperature increases the rate of reaction.

**D** Larger particle size decreases the rate of reaction.

**16**

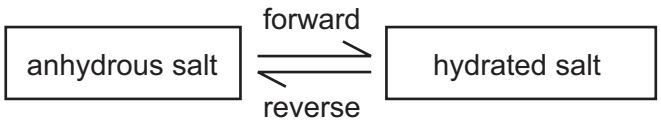

The diagram shows the change from an anhydrous salt to its hydrated form.

Which statement is correct?

**A** forward reaction requires heat and water

**B** forward reaction requires water only

**C** reverse reaction requires heat and water

**D** reverse reaction requires water only



https://xtremepape.rs/

**17** The equations for two reactions P and Q are given.

P $2\underline{NaNO_2} + O_2 \rightarrow 2NaNO_3$

Q $2\underline{HgO} \rightarrow 2Hg + O_2$

In which of these reactions does oxidation of the underlined substance occur?

| | P | Q |
|---|---|---|
| **A** | ✓ | ✓ |
| **B** | ✓ | ✗ |
| **C** | ✗ | ✓ |
| **D** | ✗ | ✗ |

**18** Which changes decrease the rate of reaction between magnesium and air?

1 heating the magnesium to a higher temperature

2 using a higher proportion of oxygen in the air

3 using magnesium ribbon instead of powdered magnesium

**A** 1, 2 and 3 **B** 1 only **C** 2 only **D** 3 only

**19** Which substance is the most acidic?

| | substance | pH |
|---|---|---|
| **A** | calcium hydroxide | 12 |
| **B** | lemon juice | 4 |
| **C** | milk | 6 |
| **D** | washing up liquid | 8 |

**20**

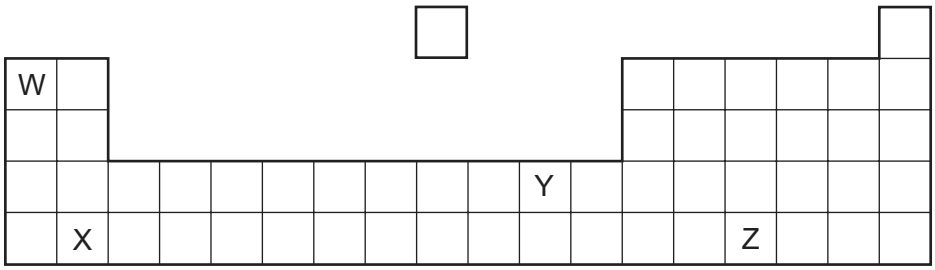

The positions of elements W, X, Y and Z in the Periodic Table are shown.

Which elements form basic oxides?

**A** W, X and Y **B** W and X only **C** Y only **D** Z only



https://xtremepape.rs/

**21** How many different salts could be made from a supply of dilute sulfuric acid, dilute hydrochloric acid, copper, magnesium oxide and zinc carbonate?

**A** 3 **B** 4 **C** 5 **D** 6

**22**

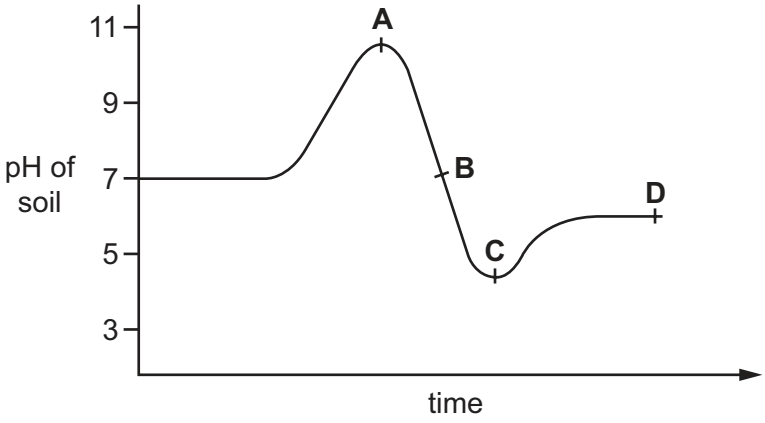

The graph shows how the pH of soil in a field changes over time.

At which point was the soil neutral?

**23** Elements in Group I of the Periodic Table react with water.

Which row describes the products made in the reaction and the trend in reactivity of the elements?

| | products | trend in reactivity |
|---|---|---|
| **A** | metal hydroxide and hydrogen | less reactive down the group |
| **B** | metal hydroxide and hydrogen | more reactive down the group |
| **C** | metal oxide and hydrogen | less reactive down the group |
| **D** | metal oxide and hydrogen | more reactive down the group |



https://xtremepape.rs/

**24** An element X has the two properties listed.

1 It acts as a catalyst.

2 It forms colourless ions.

Which of these properties suggest that X is a transition element?

| | property 1 | property 2 |
|---|---|---|
| **A** | ✓ | ✓ |
| **B** | ✓ | ✗ |
| **C** | ✗ | ✓ |
| **D** | ✗ | ✗ |

**25** An inert gas X is used to fill weather balloons.

Which descriptions of X are correct?

| | number of outer electrons in atoms of X | structure of gas X |
|---|---|---|
| **A** | 2 | single atoms |
| **B** | 2 | diatomic molecules |
| **C** | 8 | single atoms |
| **D** | 8 | diatomic molecules |

**26** The table shows the reactions of four different metals with water.

| metal | reaction |
|---|---|
| W | reacts vigorously with cold water |
| X | no reaction with water |
| Y | reacts very slowly with water, more vigorously with steam |
| Z | reacts violently with cold water |

What is the correct order of reactivity, from most reactive to least reactive?

**A** W → X → Y → Z

**B** W → Z → Y → X

**C** Z → W → X → Y

**D** Z → W → Y → X



https://xtremepape.rs/

**27** Which information about an element can be used to predict its chemical properties?

**A** boiling point

**B** density

**C** melting point

**D** position in the Periodic Table

**28** Aluminium is the most common metal in the Earth's crust.

Which is **not** a property of aluminium?

**A** low density

**B** resistance to corrosion

**C** good conductor of electricity

**D** poor conductor of heat

**29** The oxide of element X is reduced by heating with carbon.

Element X does not react with cold water, steam or dilute hydrochloric acid.

What is X?

**A** copper

**B** iron

**C** magnesium

**D** zinc

**30** Which object is **least** likely to contain aluminium?

**A** a bicycle frame

**B** a hammer

**C** a saucepan

**D** an aeroplane body

**31** Which reaction involves oxidation?

**A** heating hydrated copper(II) sulfate in the air

**B** polymerisation of ethene

**C** rusting of iron

**D** thermal decomposition of calcium carbonate



https://xtremepape.rs/

**32** Which method can be used to obtain ammonia from ammonium sulfate?

**A** Heat it with an acid.

**B** Heat it with an alkali.

**C** Heat it with an oxidising agent.

**D** Heat it with a reducing agent.

**33**

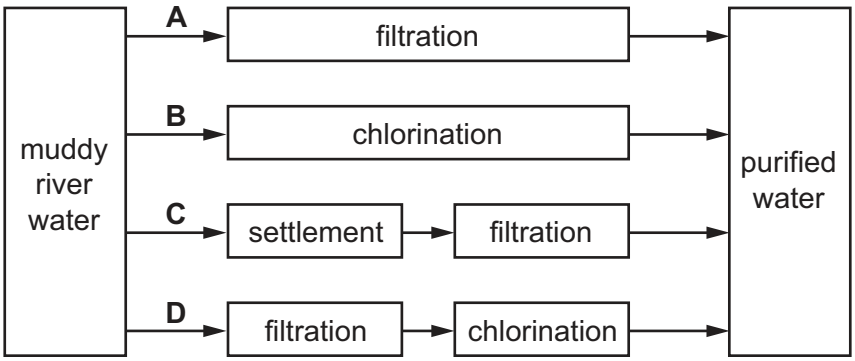

Which method of purification would produce water **most** suitable for drinking?

**34** Which statement about methane is **not** correct?

**A** It is a liquid produced by distilling petroleum.

**B** It is produced as vegetation decomposes.

**C** It is produced by animals, such as cows.

**D** It is used as a fuel.

**35** Which is an air pollutant that affects a part of the body other than the lungs and blood system?

**A** lead compounds

**B** nitrogen

**C** oxides of nitrogen

**D** sulfur dioxide

© UCLES 2014


https://xtremepape.rs/

**36** Increasing the number of atoms in one molecule of a hydrocarbon increases the amount of energy released when it burns.

What is the correct order?

| | less energy released | → | more energy released |
|---|---|---|---|
| **A** | ethene | ethane | methane |
| **B** | ethene | methane | ethane |
| **C** | methane | ethane | ethene |
| **D** | methane | ethene | ethane |

**37** Which molecular structure shows hexene?

**A**

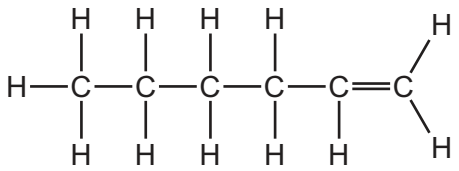

**B**

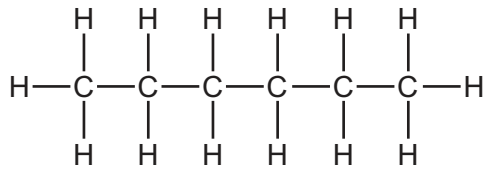

**C**

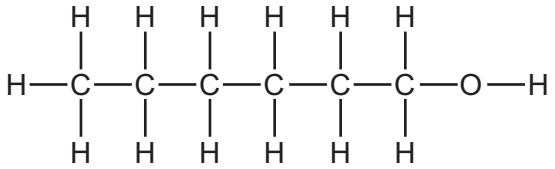

**D**

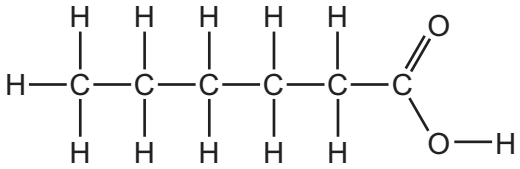

**38**

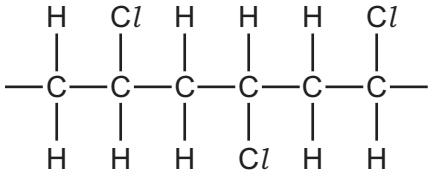

The diagram shows three repeat units in the structure of an addition polymer.

Which alkene monomer is used to make this polymer?

**A**

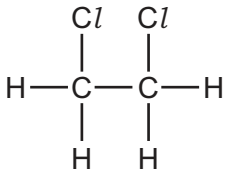

**B**

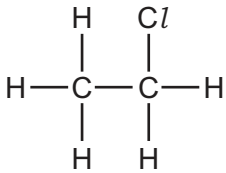

**C**

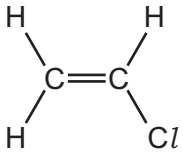

**D**

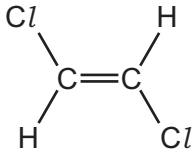



https://xtremepape.rs/

**39** Which statement about alkenes is **not** correct?

**A** The functional group is C=C.

**B** The structural difference between one member and the next is $-CH_3-$.

**C** They form a homologous series.

**D** They turn aqueous bromine from brown to colourless.

**40** Ethanol can be manufactured from substance X.

$$\text{substance X} + \text{steam} \xrightarrow{\text{catalyst}} \text{ethanol}$$

What is substance X?

**A** carbon dioxide

**B** ethene

**C** hydrogen

**D** oxygen



https://xtremepape.rs/

**BLANK PAGE**



https://xtremepape.rs/

**BLANK PAGE**



https://xtremepape.rs/

**BLANK PAGE**



https://xtremepape.rs/

# DATA SHEET
## The Periodic Table of the Elements

| Group I | Group II | | | | | | | | | | | Group III | Group IV | Group V | Group VI | Group VII | Group 0 |
|---|---|---|---|---|---|---|---|---|---|---|---|---|---|---|---|---|---|
| | | | | | | | 1 **H** Hydrogen 1 | | | | | | | | | | 4 **He** Helium 2 |
| 7 **Li** Lithium 3 | 9 **Be** Beryllium 4 | | | | | | | | | | | 11 **B** Boron 5 | 12 **C** Carbon 6 | 14 **N** Nitrogen 7 | 16 **O** Oxygen 8 | 19 **F** Fluorine 9 | 20 **Ne** Neon 10 |
| 23 **Na** Sodium 11 | 24 **Mg** Magnesium 12 | | | | | | | | | | | 27 **Al** Aluminium 13 | 28 **Si** Silicon 14 | 31 **P** Phosphorus 15 | 32 **S** Sulfur 16 | 35.5 **Cl** Chlorine 17 | 40 **Ar** Argon 18 |
| 39 **K** Potassium 19 | 40 **Ca** Calcium 20 | 45 **Sc** Scandium 21 | 48 **Ti** Titanium 22 | 51 **V** Vanadium 23 | 52 **Cr** Chromium 24 | 55 **Mn** Manganese 25 | 56 **Fe** Iron 26 | 59 **Co** Cobalt 27 | 59 **Ni** Nickel 28 | 64 **Cu** Copper 29 | 65 **Zn** Zinc 30 | 70 **Ga** Gallium 31 | 73 **Ge** Germanium 32 | 75 **As** Arsenic 33 | 79 **Se** Selenium 34 | 80 **Br** Bromine 35 | 84 **Kr** Krypton 36 |
| 85 **Rb** Rubidium 37 | 88 **Sr** Strontium 38 | 89 **Y** Yttrium 39 | 91 **Zr** Zirconium 40 | 93 **Nb** Niobium 41 | 96 **Mo** Molybdenum 42 | **Tc** Technetium 43 | 101 **Ru** Ruthenium 44 | 103 **Rh** Rhodium 45 | 106 **Pd** Palladium 46 | 108 **Ag** Silver 47 | 112 **Cd** Cadmium 48 | 115 **In** Indium 49 | 119 **Sn** Tin 50 | 122 **Sb** Antimony 51 | 128 **Te** Tellurium 52 | 127 **I** Iodine 53 | 131 **Xe** Xenon 54 |
| 133 **Cs** Caesium 55 | 137 **Ba** Barium 56 | 139 **La** Lanthanum 57 * | 178 **Hf** Hafnium 72 | 181 **Ta** Tantalum 73 | 184 **W** Tungsten 74 | 186 **Re** Rhenium 75 | 190 **Os** Osmium 76 | 192 **Ir** Iridium 77 | 195 **Pt** Platinum 78 | 197 **Au** Gold 79 | 201 **Hg** Mercury 80 | 204 **Tl** Thallium 81 | 207 **Pb** Lead 82 | 209 **Bi** Bismuth 83 | **Po** Polonium 84 | **At** Astatine 85 | **Rn** Radon 86 |
| **Fr** Francium 87 | 226 **Ra** Radium 88 | 227 **Ac** Actinium 89 † | | | | | | | | | | | | | | | |

| | | | | | | | | | | | | | |
|---|---|---|---|---|---|---|---|---|---|---|---|---|---|
| 140 **Ce** Cerium 58 | 141 **Pr** Praseodymium 59 | 144 **Nd** Neodymium 60 | **Pm** Promethium 61 | 150 **Sm** Samarium 62 | 152 **Eu** Europium 63 | 157 **Gd** Gadolinium 64 | 159 **Tb** Terbium 65 | 162 **Dy** Dysprosium 66 | 165 **Ho** Holmium 67 | 167 **Er** Erbium 68 | 169 **Tm** Thulium 69 | 173 **Yb** Ytterbium 70 | 175 **Lu** Lutetium 71 |
| 232 **Th** Thorium 90 | **Pa** Protactinium 91 | 238 **U** Uranium 92 | **Np** Neptunium 93 | **Pu** Plutonium 94 | **Am** Americium 95 | **Cm** Curium 96 | **Bk** Berkelium 97 | **Cf** Californium 98 | **Es** Einsteinium 99 | **Fm** Fermium 100 | **Md** Mendelevium 101 | **No** Nobelium 102 | **Lr** Lawrencium 103 |

*58-71 Lanthanoid series
†90-103 Actinoid series

Key

| a |
|---|
| **X** |
| b |

a = relative atomic mass
**X** = atomic symbol
b = proton (atomic) number

The volume of one mole of any gas is 24 $dm^3$ at room temperature and pressure (r.t.p.).

Permission to reproduce items where third-party owned material protected by copyright is included has been sought and cleared where possible. Every reasonable effort has been made by the publisher (UCLES) to trace copyright holders, but if any items requiring clearance have unwittingly been included, the publisher will be pleased to make amends at the earliest possible opportunity.

Cambridge International Examinations is part of the Cambridge Assessment Group. Cambridge Assessment is the brand name of University of Cambridge Local Examinations Syndicate (UCLES), which is itself a department of the University of Cambridge.

© UCLES 2014



https://xtremepape.rs/